Assignment 2

Geometry Construction

Due date : 15 June 2004

Title block

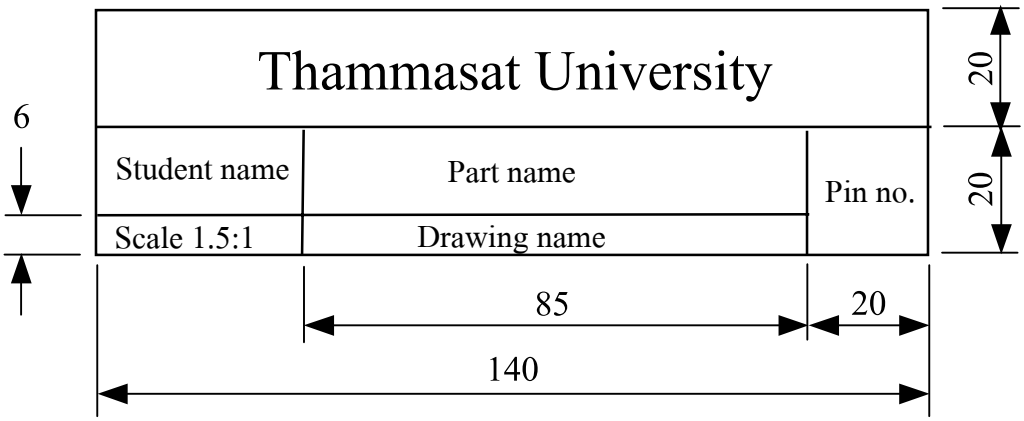

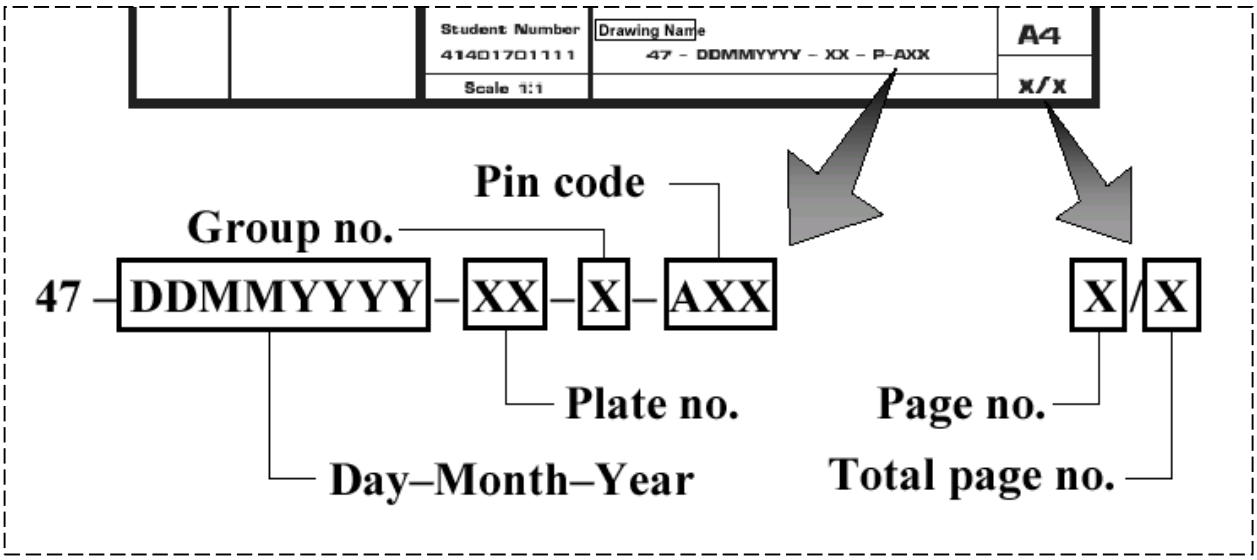

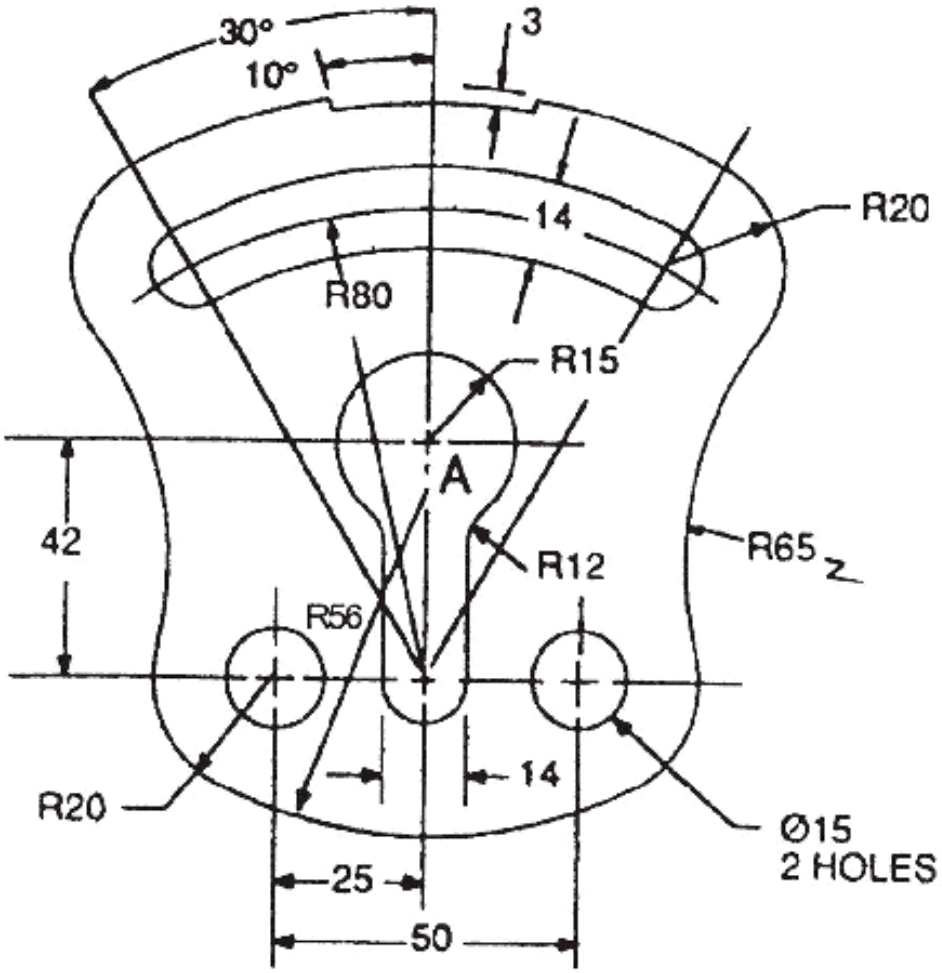

Using Layout A–3, draw the key way slot in scale 1.5:1.

Omit dimensions and notes.

Name :	ID No :	Pin No :
Faculty of Engineering, Thammasat University	Plate 1 : Key Way Slot	Date :